MATH IN THE MARSH

LEARNING LOG 5

NAME _____ **DATE**_____

Wetland Birds - What are their adaptations for feeding, wading, diving, swimming, or flying?

Circle the parts of the body that help *ʻalae keʻokeʻo* to swim. Explain how this helps the bird to swim.	***ʻAlae keʻokeʻo* – Hawaiian coot** 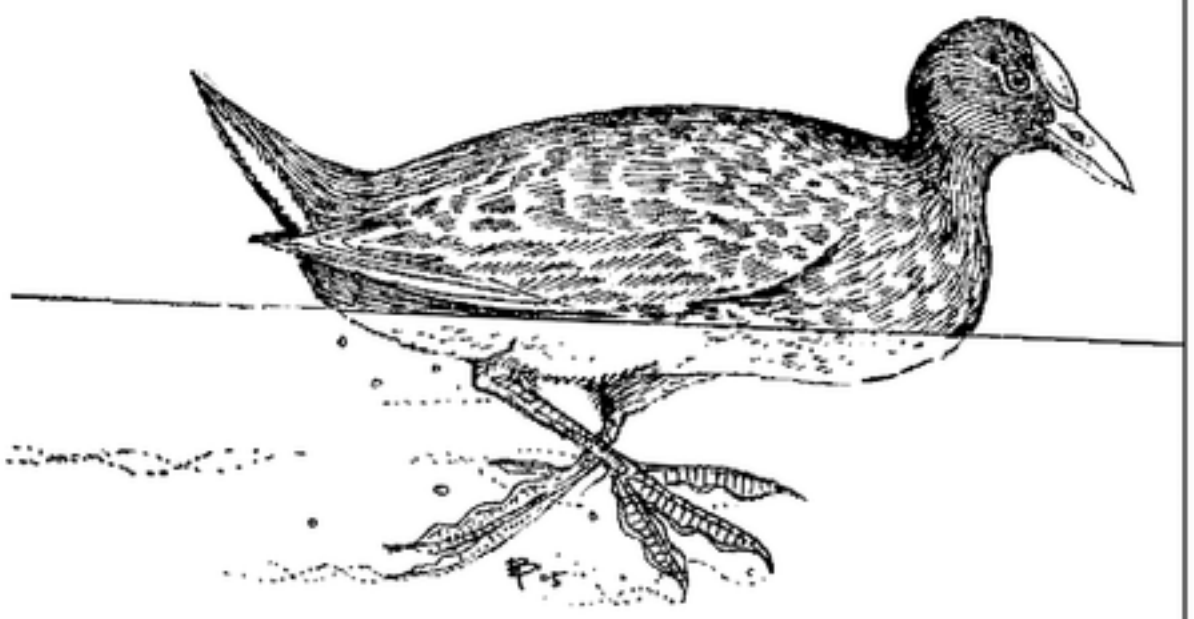
Circle the parts of the body that make the *koloa* a good diver. How does this help the *koloa* to dive?	***Koloa* – Hawaiian duck** 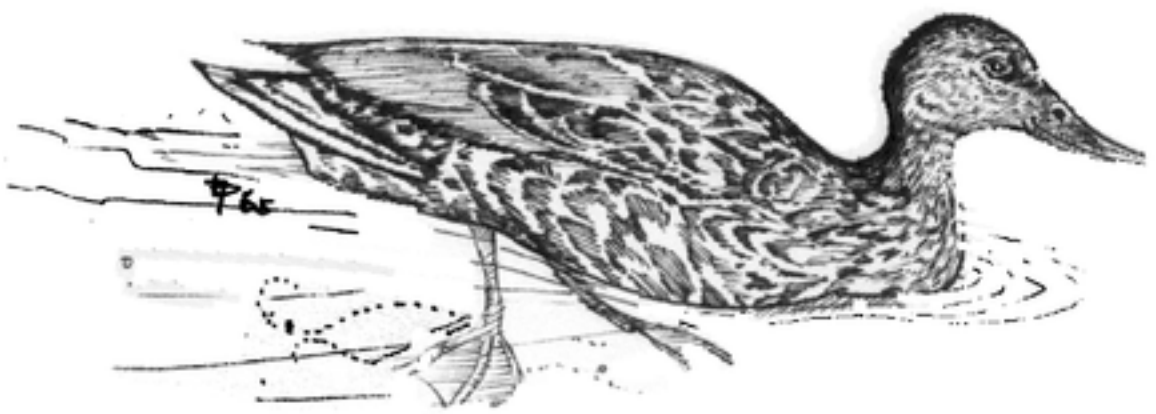

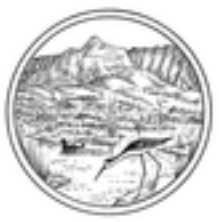

***Āeʻo* – Hawaiian stilt** Circle the parts of the body that help *āeʻo* to find food in the mud. Explain how this helps the *āeʻo* find food.	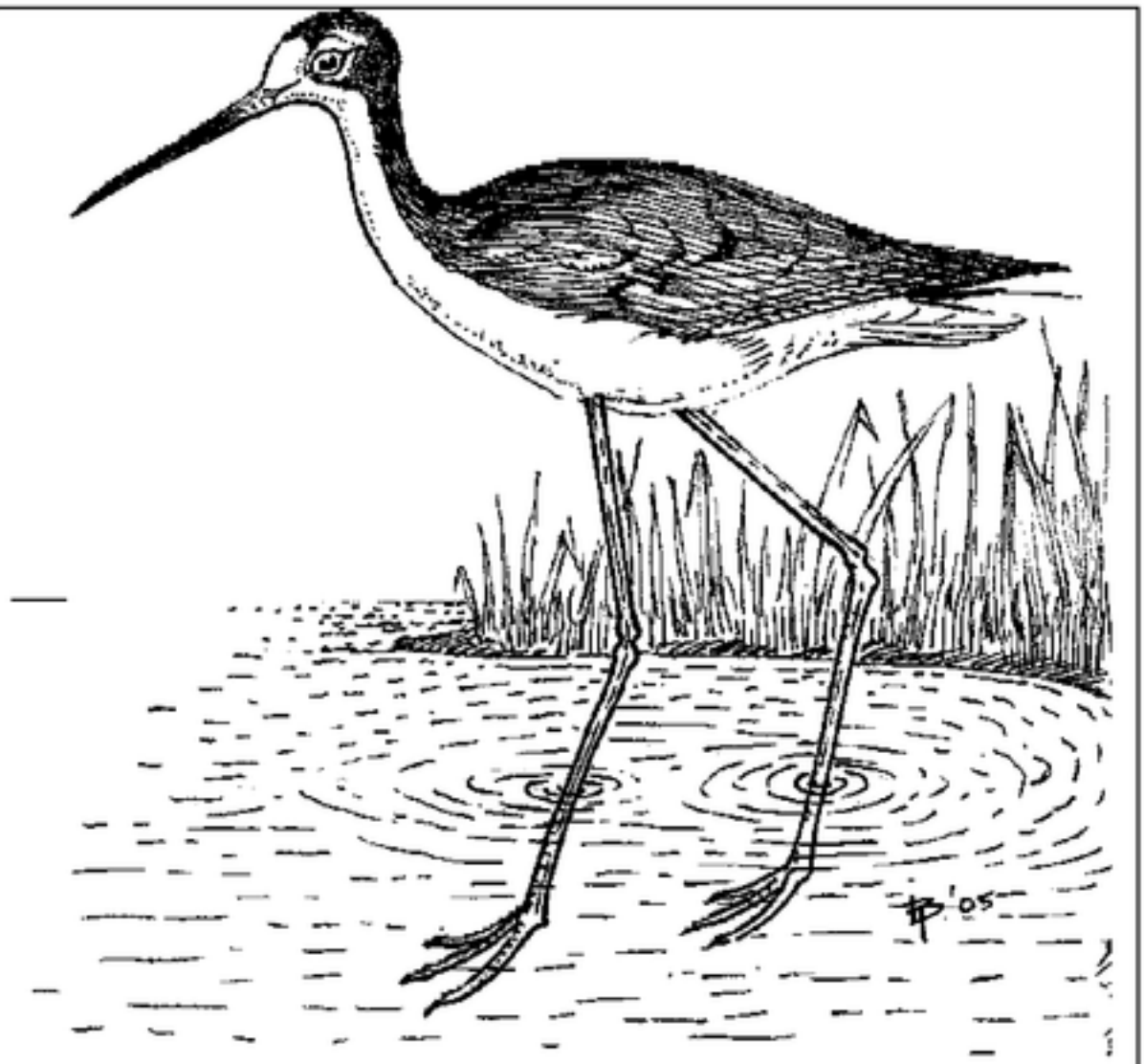
***ʻAlae ʻula* – Hawaiian gallinule or moorhen** Circle the parts of the body that help the *ʻalae ʻula* to fly. Explain your answer.	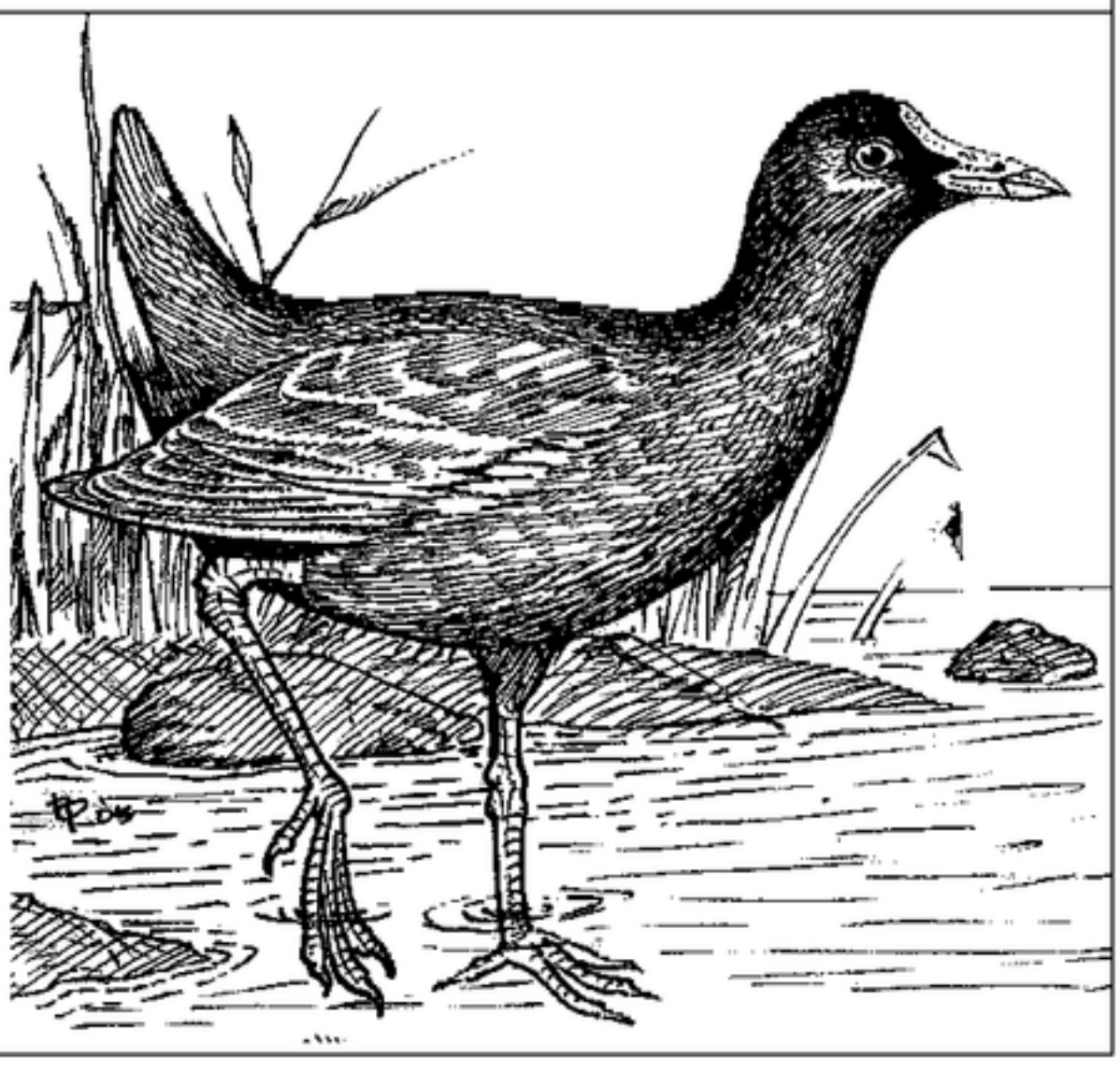

Project Aloha ʻĀina © 2007 Pacific American Foundation

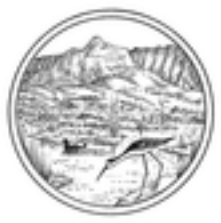

***ʻAukuʻu* – Black-crowned night-heron** Circle the parts of the body that help the *ʻaukuʻu* to find food. Explain your answer.	
Wetland Plant	**What are its structures for floating and rooting?**
Water lily Circle the part of the water lily that helps it to float. Draw a box around the part of the lily that holds it in place.	